11.1.21

Blue – Multiply by 4

twinkl.co.uk

True or False?

Multiply by 4.

$$3 \times 2 + 3 \times 2 = 3 \times 4$$

White Rose Maths

twinkl.co.uk

True or False?

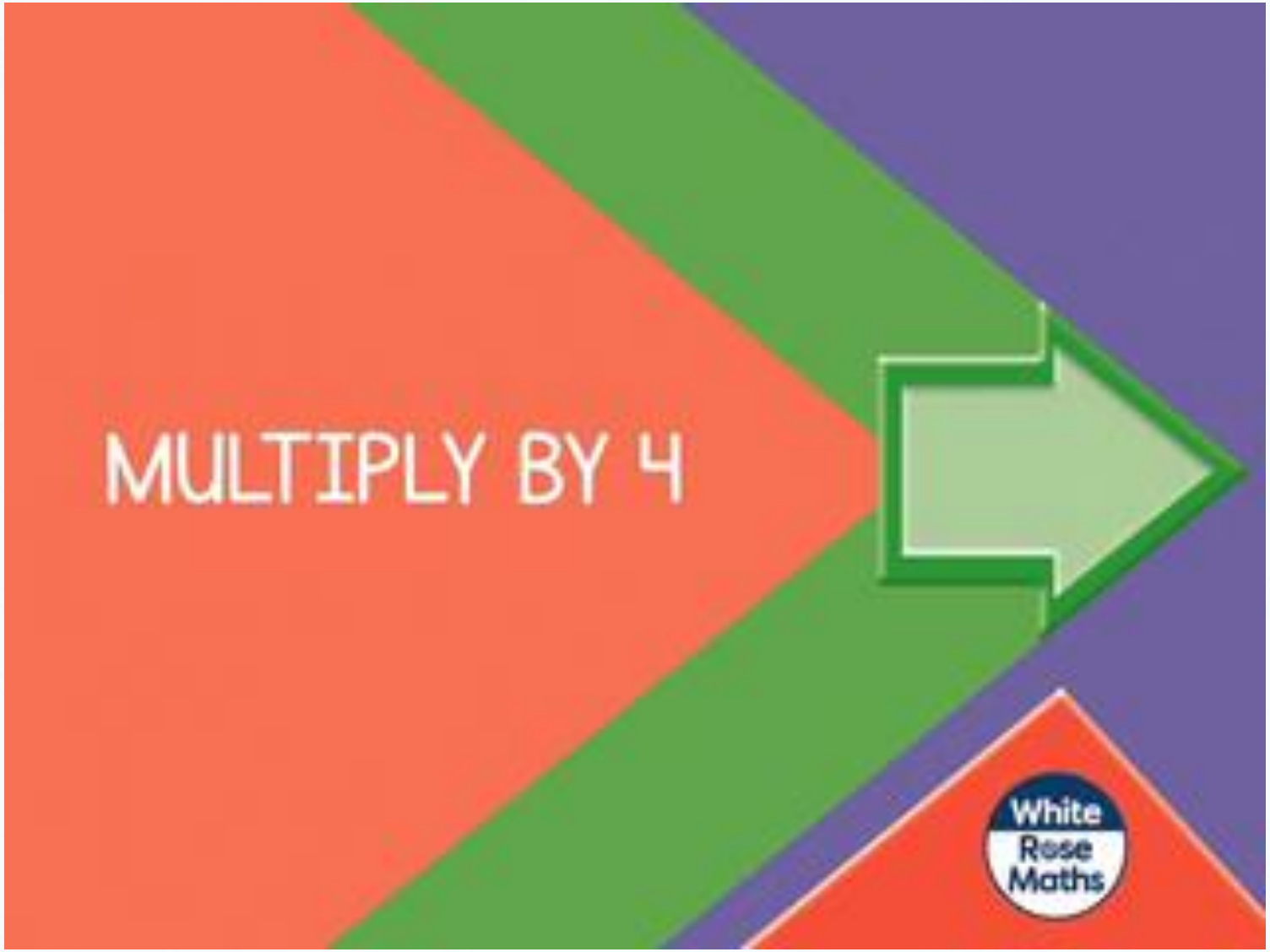

Multiply by 4.

True

$3 \times 2 + 3 \times 2 = 12$

$3 \times 4 = 12$

twinkl.co.uk

If you have problems watching this video please find the video file with today's activities.

twinkl.co.uk

1)

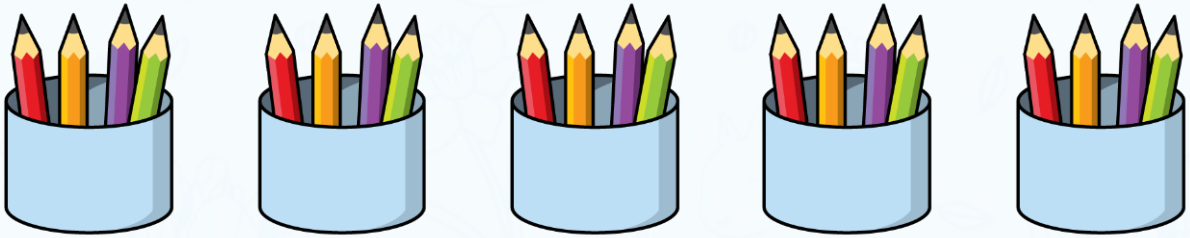

How many pencils?

2)

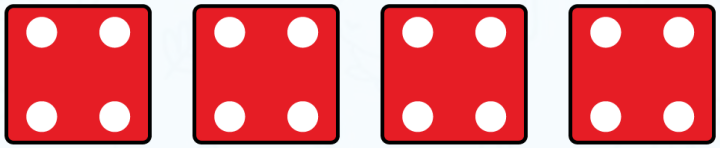

How many spots?

3)

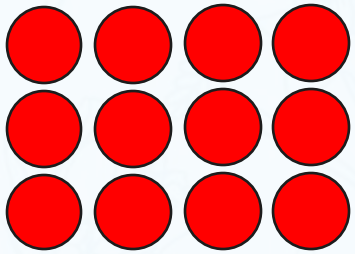

Here is an array.

How many groups of 4 are there?

twinkl.co.uk

1)

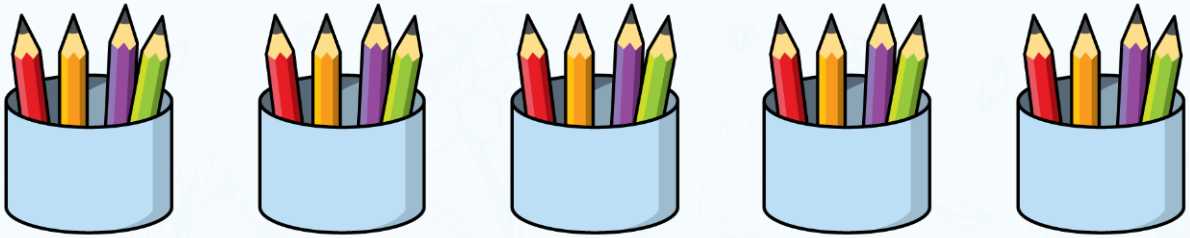

How many pencils?

20

2)

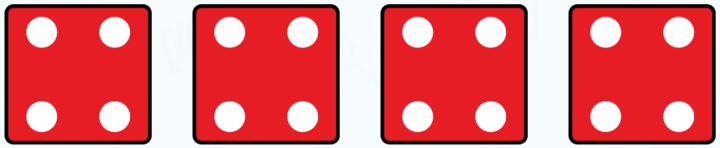

How many spots?

16

3)

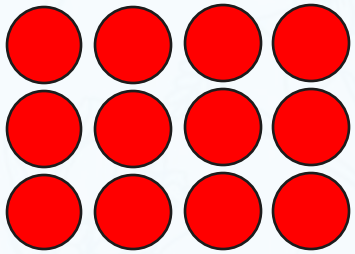

Here is an array.

How many groups of 4 are there? 3

twinkl.co.uk

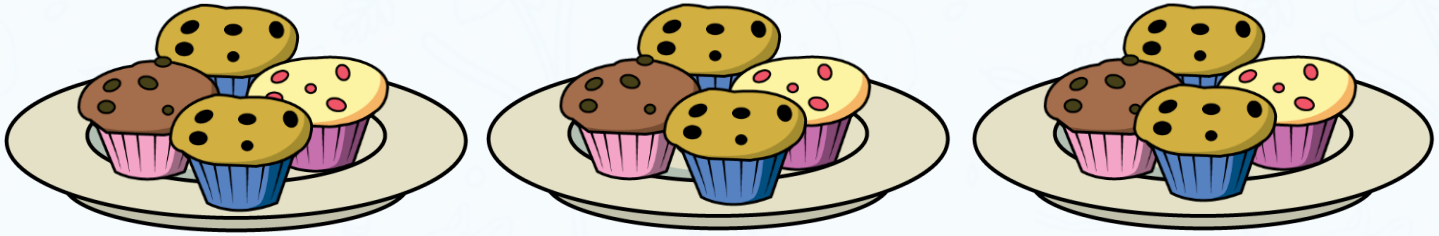

What do you see?

There are ____ equal groups of ____

$\square + \square + \square = \square$

$\square \times \square = \square$

$\square \times \square = \square$

twinkl.co.uk

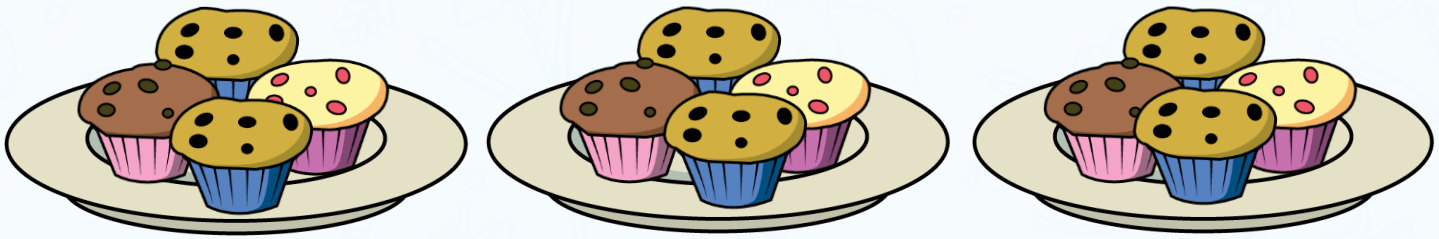

What do you see?

There are 3 equal groups of 4

4 + 4 + 4 = 12

3 × 4 = 12

4 × 3 = 12

twinkl.co.uk

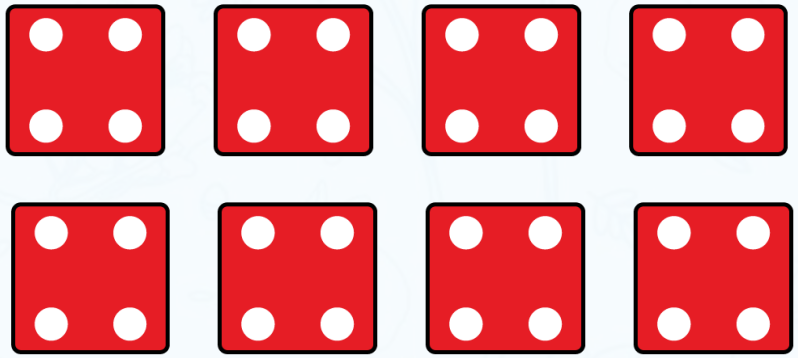

What do you see?

Have a think

8 groups of 4 spots

$4 + 4 + 4 + 4 + 4 + 4 + 4 + 4 = 32$

$8 \times 4 = 32$

$4 \times 8 = 32$

twinkl.co.uk

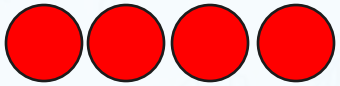

$1 \times 4 = 4$

$4 \times 1 = 4$

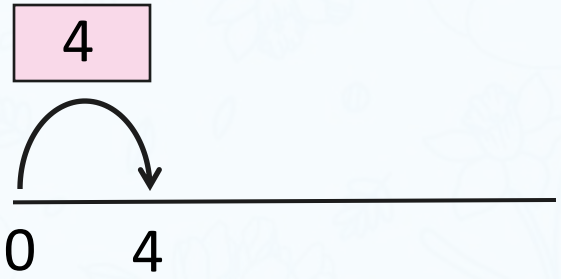

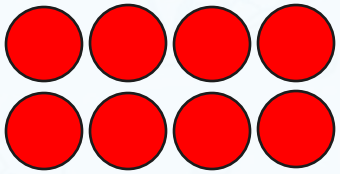

$2 \times 4 = 8$

$4 \times 2 = 8$

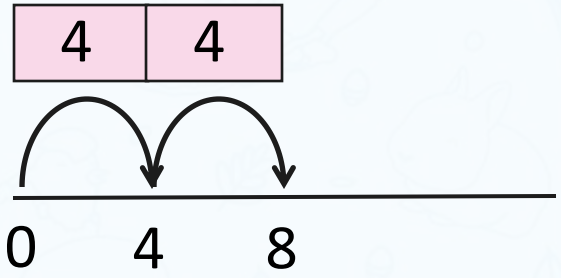

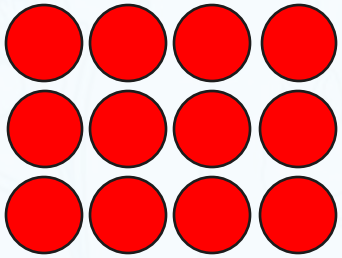

$3 \times 4 = 12$

$4 \times 3 = 12$

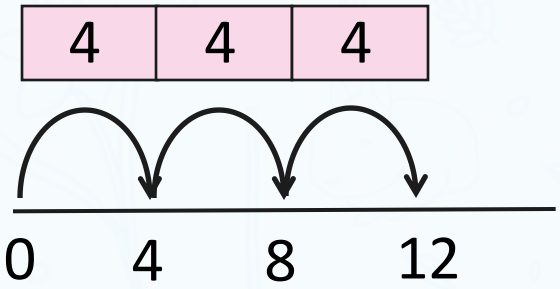

twinkl.co.uk

Draw a picture to represent each number story.

$$2 \times 4 = 8 \quad \text{or} \quad 4 \times 2 = 8$$

Amir has 2 plates of cakes. Each plate has 4 cakes.

Amir has 4 plates of cakes. Each plate has 2 cakes.

twinkl.co.uk

Now complete your work sheet.

twinkl.co.uk

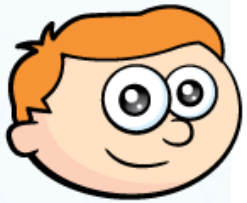

To multiply by 4, you take the number you are multiplying and double it twice.

4×1

1	double →	1	1	double →	1	1	1	1

4×2

2	double →	2	2	double →	2	2	2	2

$4 \times$ 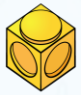

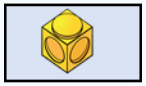	double →	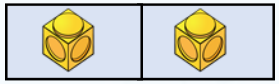	double →	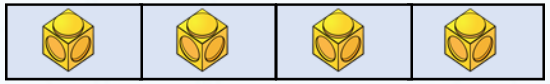			

twinkl.co.uk

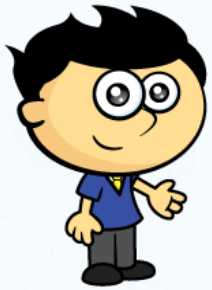

4×9 is the same as $4 \times 3 \times 3$

Have a think

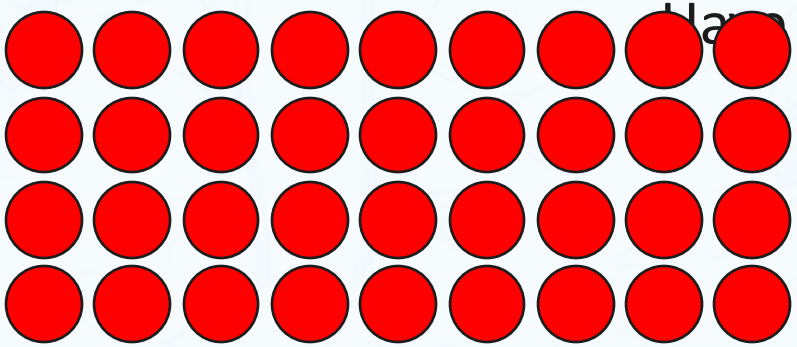

4×9

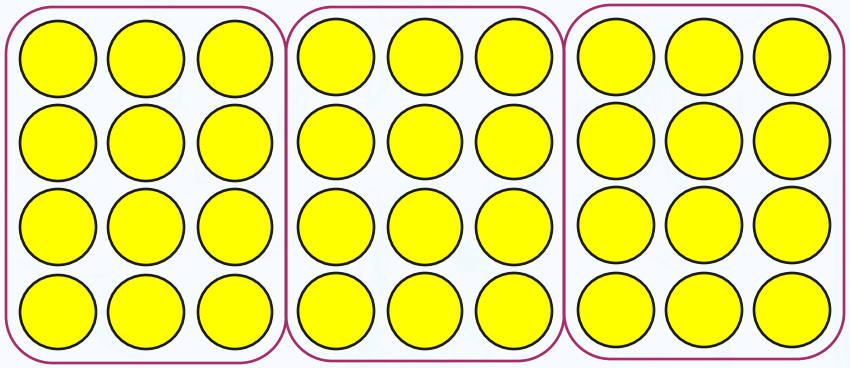

4×9

4×3 4×3 4×3

twinkl.co.uk

Now play Hit the Button game selecting x4.

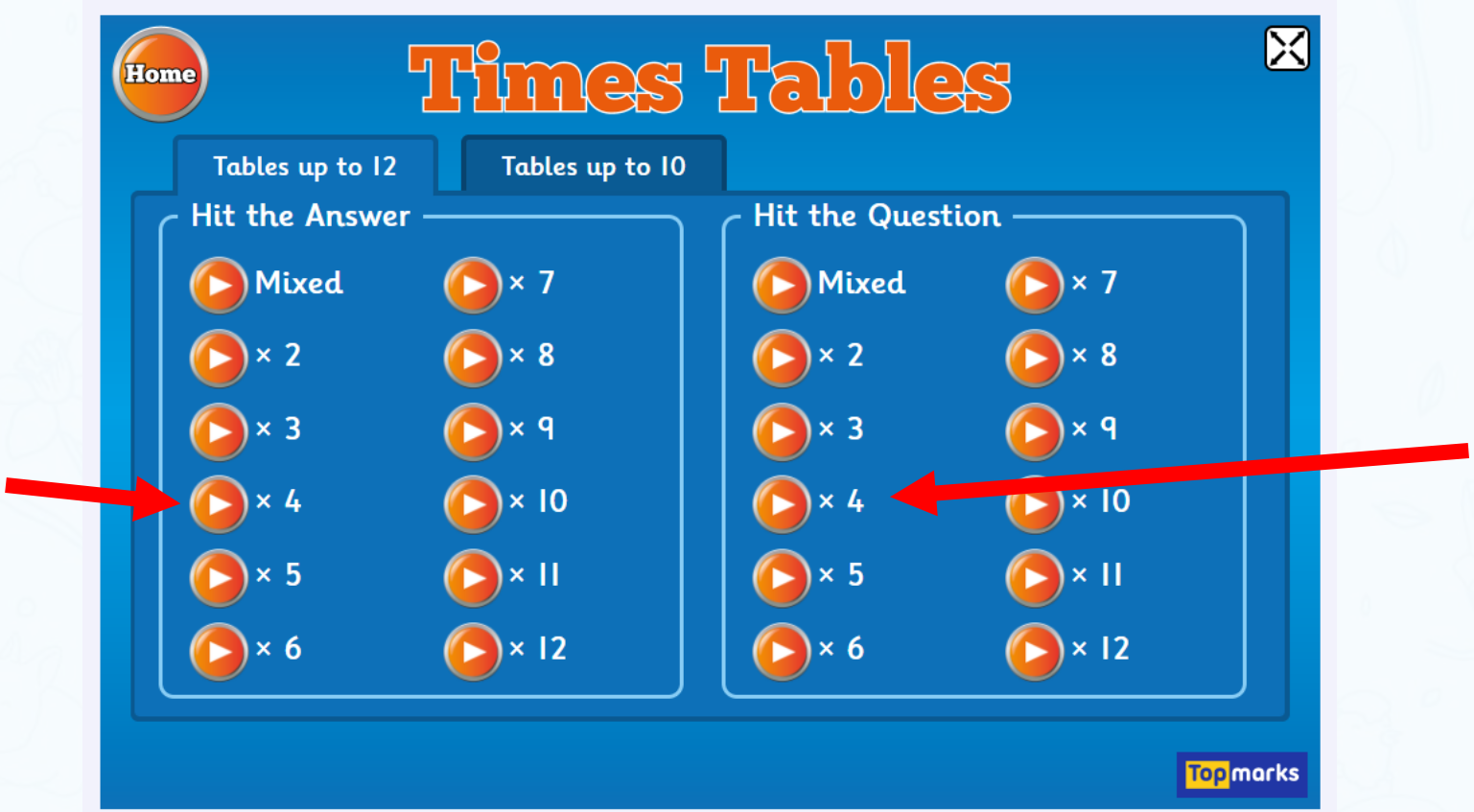

https://www.topmarks.co.uk/maths-games/hit-the-button

twinkl.co.uk