13.1.21

Green –
Add equal groups

twinkl.co.uk

True or False?

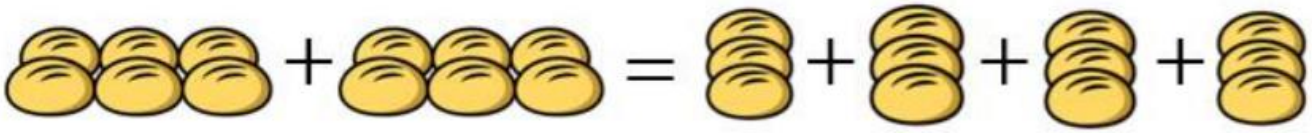

Add equal groups

White Rose Maths

twinkl.co.uk

True or False?

Add equal groups

True

6 + 6 is equal to 3 + 3 + 3 + 3

White Rose Maths

twinkl.co.uk

ADD EQUAL GROUPS

White Rose Maths

twinkl.co.uk

1)

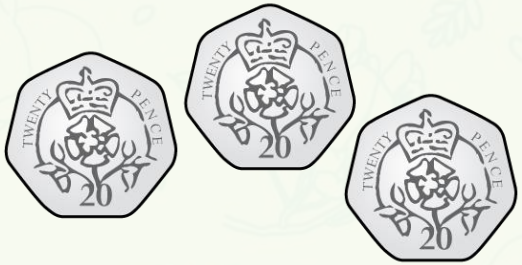

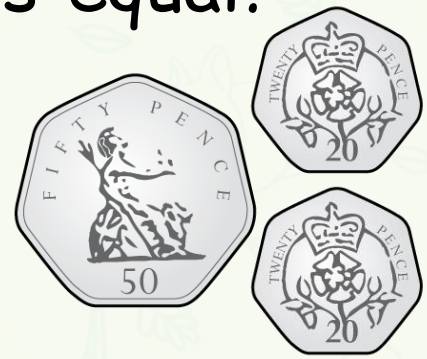

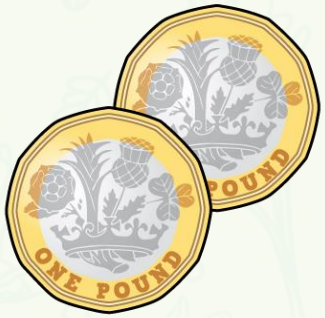

Are the groups equal?

2) Draw 3 equal groups with 3 triangles in each group.

3) How many triangles have you drawn altogether?

twinkl.co.uk

1)

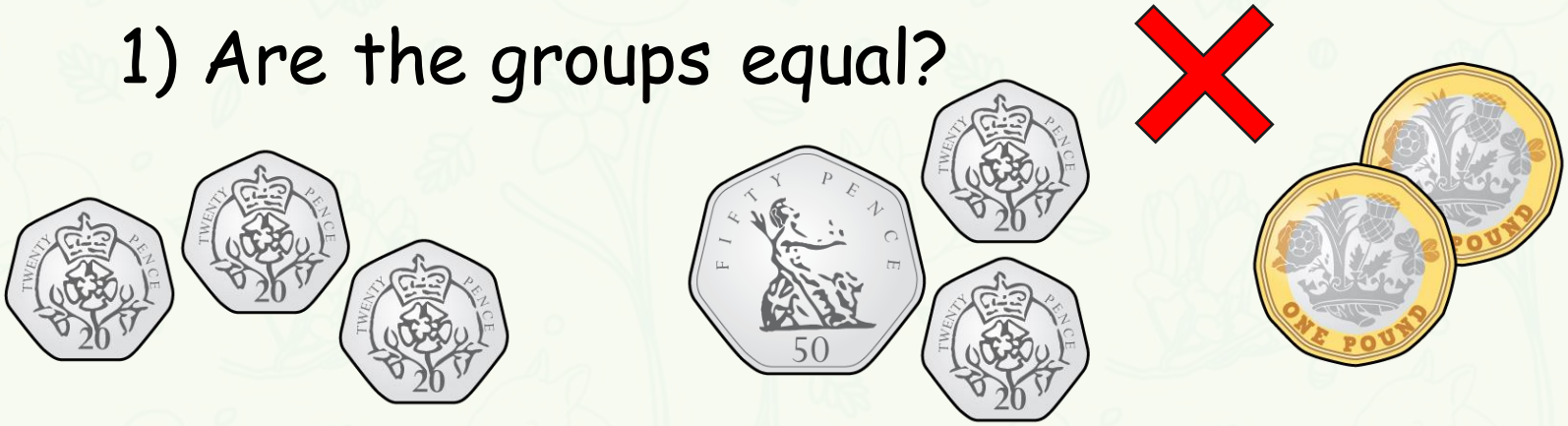

Are the groups equal?

2)

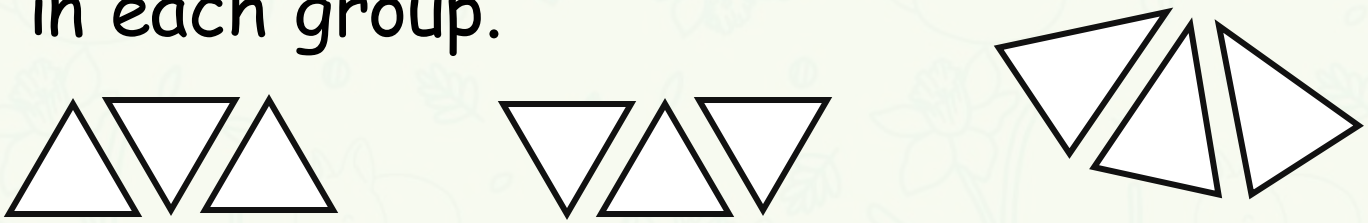

Draw 3 equal groups with 3 triangles in each group.

3) How many triangles have you drawn altogether? 9

twinkl.co.uk

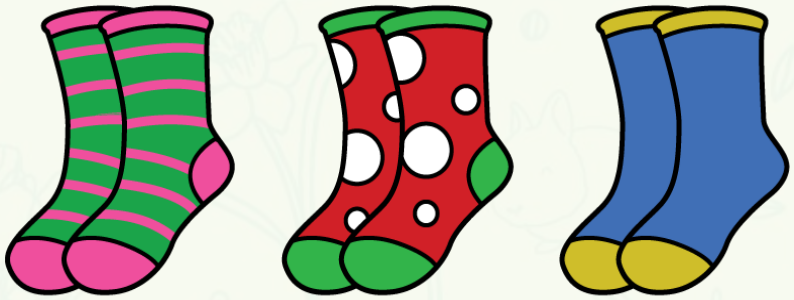

There are $\boxed{3}$ equal groups of $\boxed{2}$

$$\boxed{2} + \boxed{2} + \boxed{2} = \boxed{6}$$

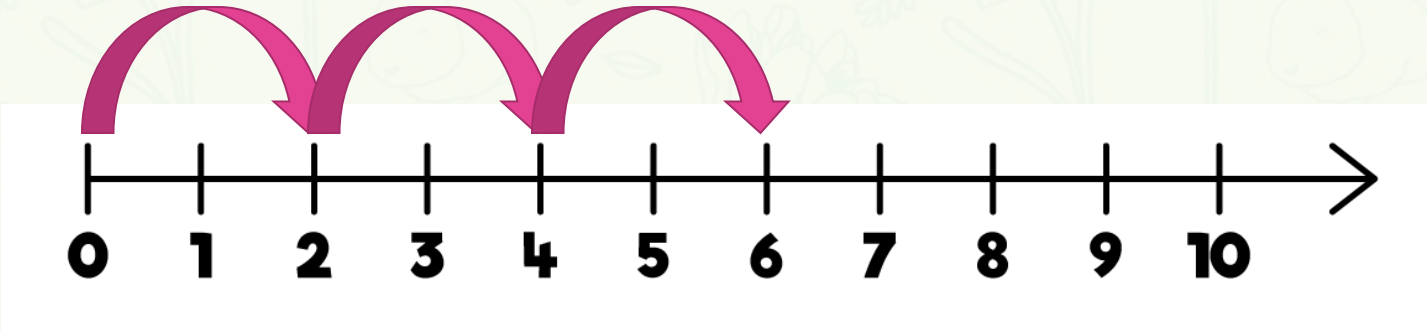

twinkl.co.uk

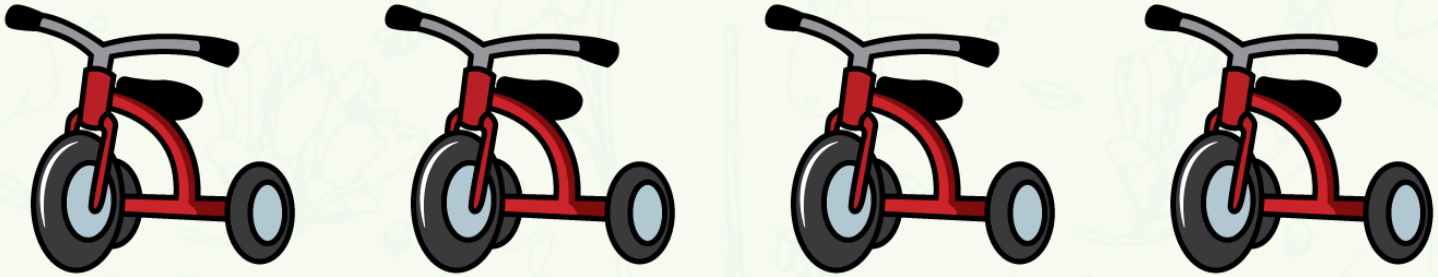

There are 3 wheels on each tricycle.

There are 4 tricycles.

There are 4 equal groups of 3

3 + 3 + 3 + 3 = 12

twinkl.co.uk

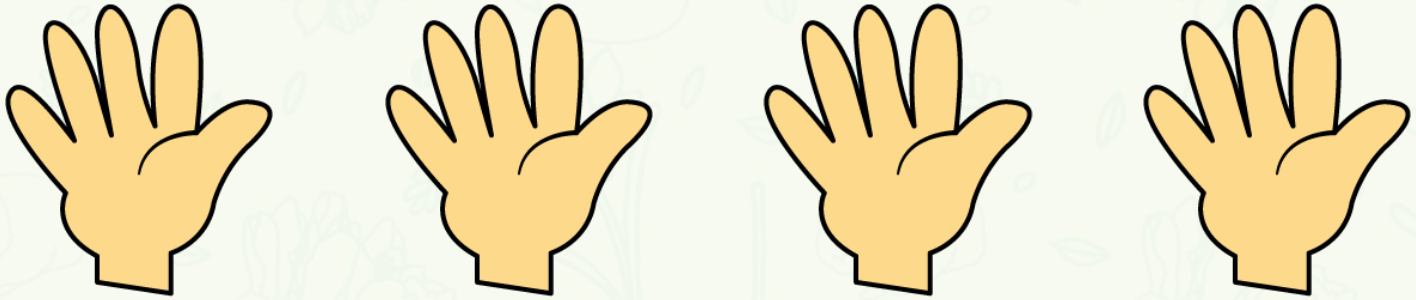

There are 4 equal groups of 5

1	2	3	4	5	6	7	8	9	10
11	12	13	14	15	16	17	18	19	20
21	22	23	24	25	26	27	28	29	30

5 + 5 + 5 + 5 = 20

twinkl.co.uk

Have a go at the questions 1 and 2 on the worksheet

twinkl.co.uk

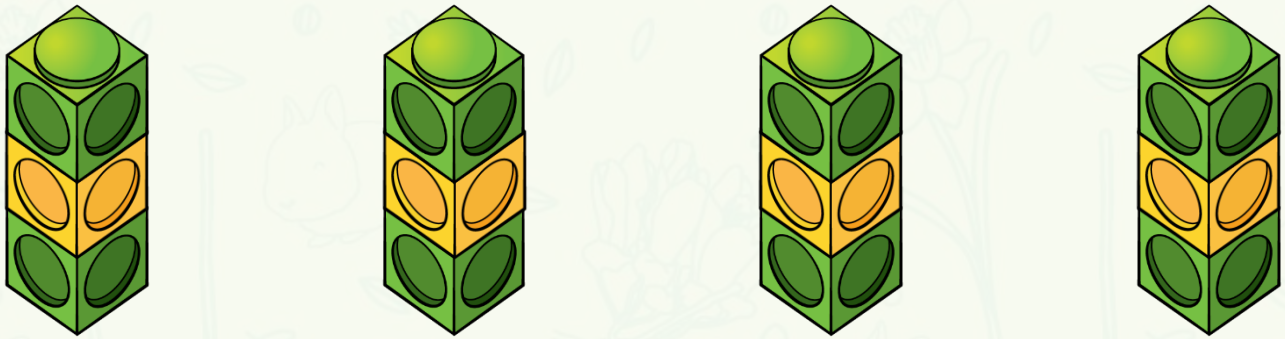

$\boxed{3} + \boxed{3} + \boxed{3} + \boxed{3} = \boxed{12}$

There are $\boxed{4}$ equal groups of $\boxed{3}$

twinkl.co.uk

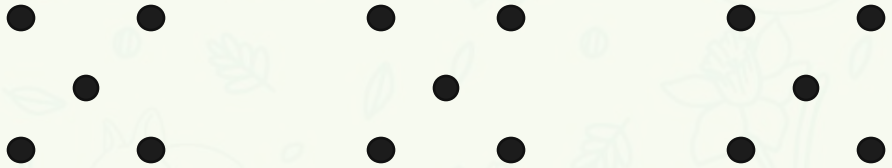

$\boxed{5} + \boxed{5} + \boxed{5} = \boxed{15}$

There are $\boxed{3}$ equal groups of $\boxed{5}$

twinkl.co.uk

Now complete your work sheet.

twinkl.co.uk