Monday 1st February 2021

Red Group

To calculate the area of these triangles, multiply the base by the height and divide by 2.

(b × h) ÷ 2

1.

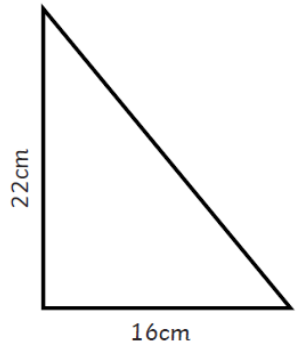

area =

2.

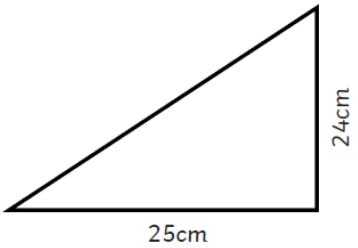

area =

3.

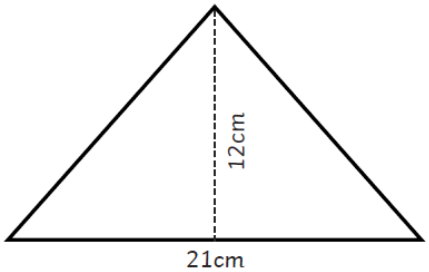

area =

4.

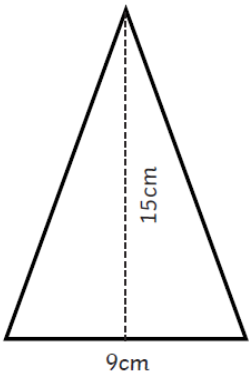

area =

5.

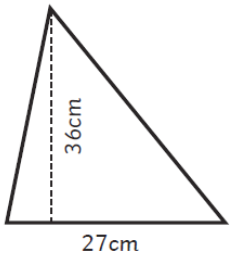

area =

6.

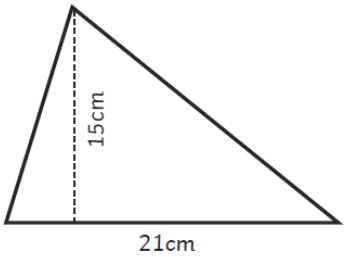

area =