Monday 25th January 2021

Red Group

Perimeter

I am learning to calculate the perimeter of shapes.

Calculate the perimeter of each of these shapes. Write the answer inside the shape. Always check the units of measure and remember that these drawings are not to scale!

1)

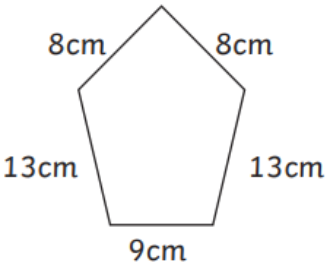

2)

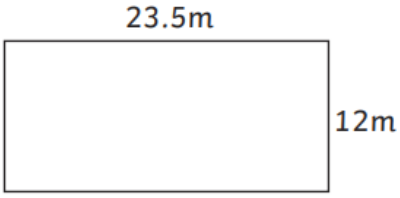

3)

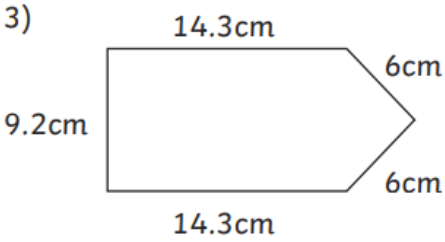

4)

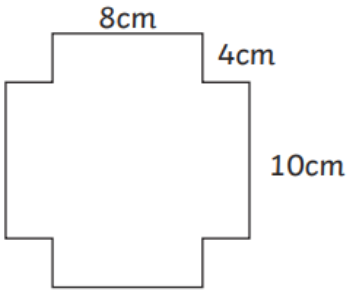

5)

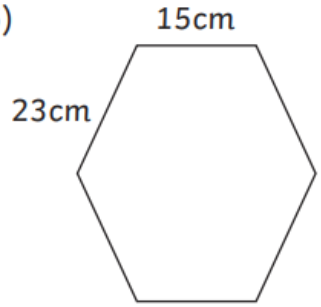

6)

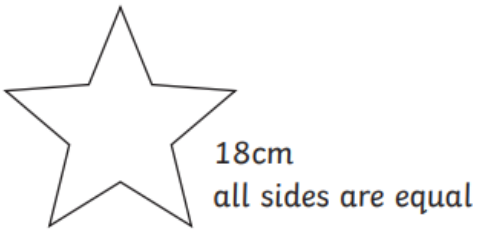

7)

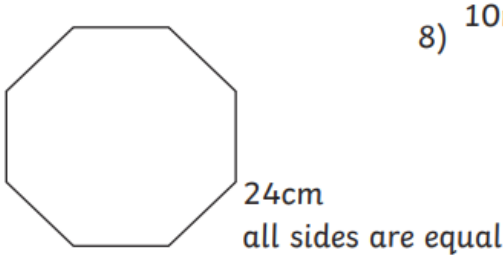

8)

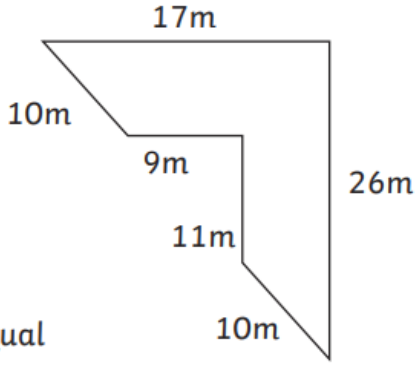