12.1.21

Red – Multiply by 8

twinkl.co.uk

True or False?

Multiply by 8

All rows give the same answer as 8×8

8×8							
4×8				4×8			
2×8		2×8		2×8		2×8	
1×8	1×8	1×8	1×8	1×8	1×8	1×8	1×8

White Rose Maths

twinkl.co.uk

True or False?

Multiply by 8

True

Each row is equal to 64

White Rose Maths

twinkl.co.uk

MULTIPLY BY 8

White Rose Maths

twinkl.co.uk

1)

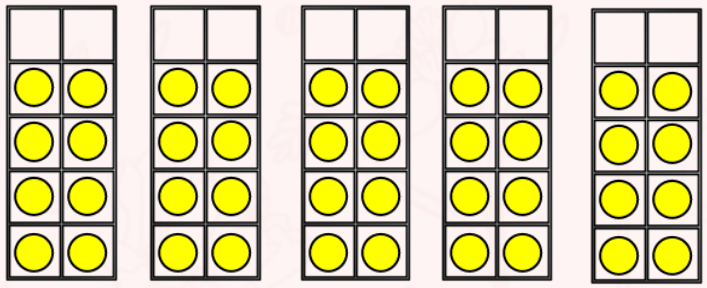

How many counters altogether?

2) Complete the repeated additions

$8 + 8 =$

$8 + 8 + 8 =$

$8 + 8 + 8 + 8 =$

3)

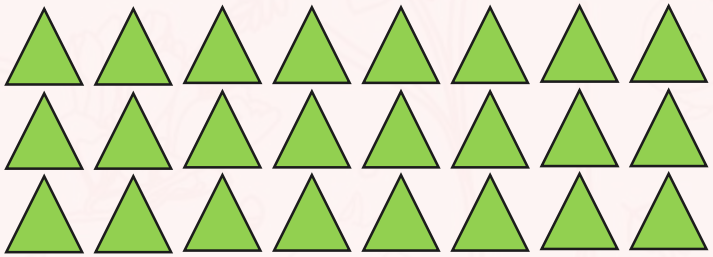

Here is an array.

How many groups of 8 are there?

twinkl.co.uk

1)

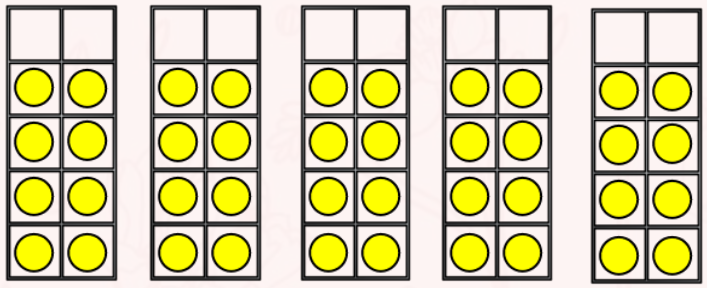

How many counters altogether?

40

2) Complete the repeated additions

$8 + 8 = 16$

$8 + 8 + 8 = 24$

$8 + 8 + 8 + 8 = 32$

3)

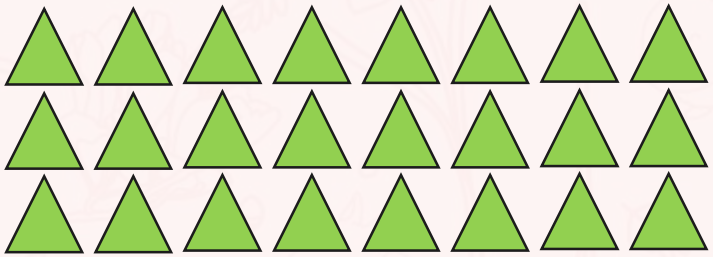

Here is an array.

How many groups of 8 are there? 3

twinkl.co.uk

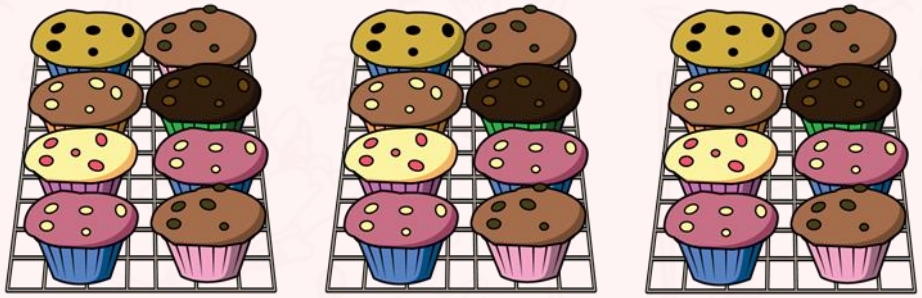

What do you see?

There are 3 equal groups of 8

8 + 8 + 8 = 24

3 × 8 = 24

8 × 3 = 24

twinkl.co.uk

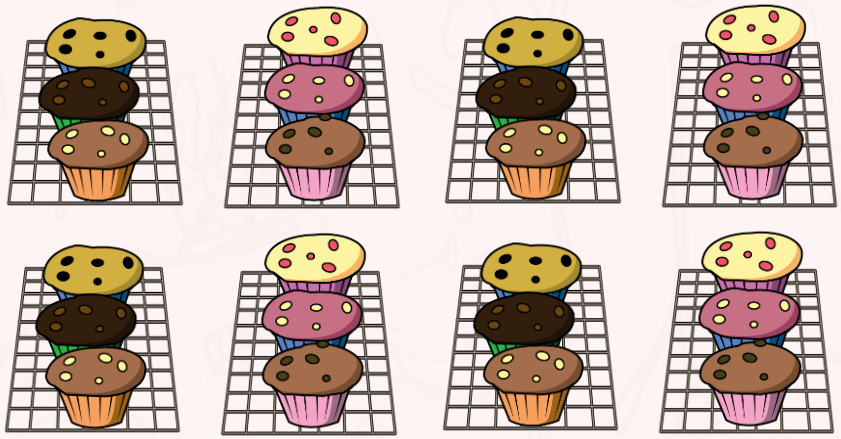

What do you see?

Have a think

8 groups of 3 cakes

$3 + 3 + 3 + 3 + 3 + 3 + 3 + 3 = 24$

$8 \times 3 = 24$

$3 \times 8 = 24$

twinkl.co.uk

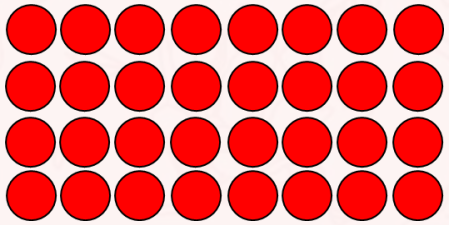

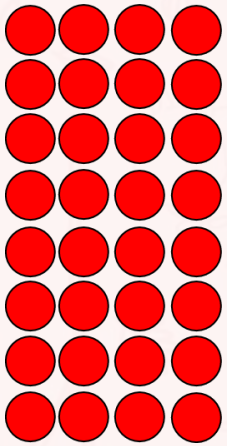

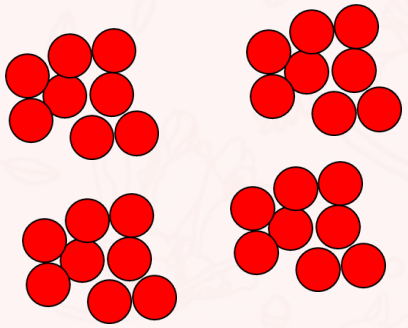

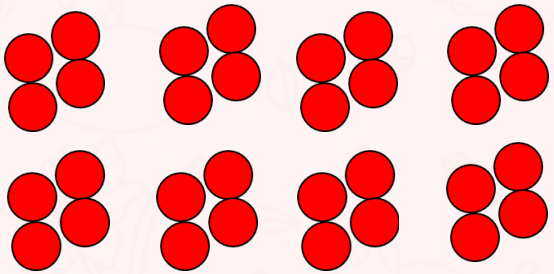

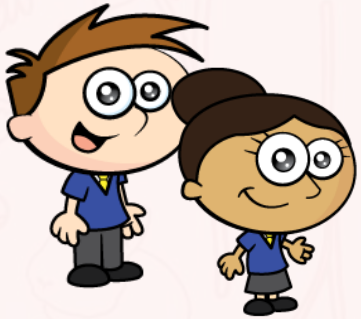

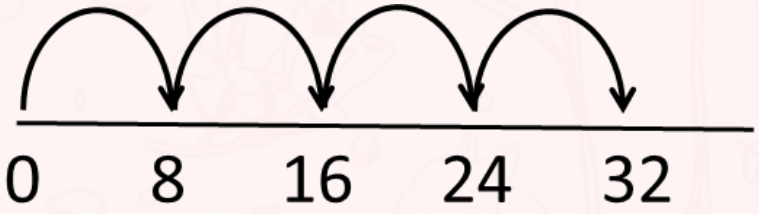

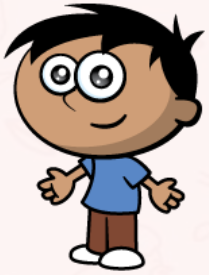

The children are finding different ways to represent 4×8

8	8	8	8

4	4	4	4	4	4	4	4

twinkl.co.uk

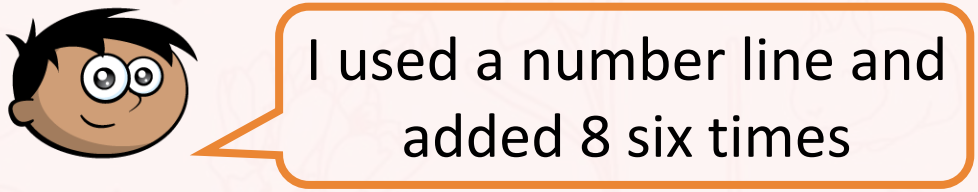

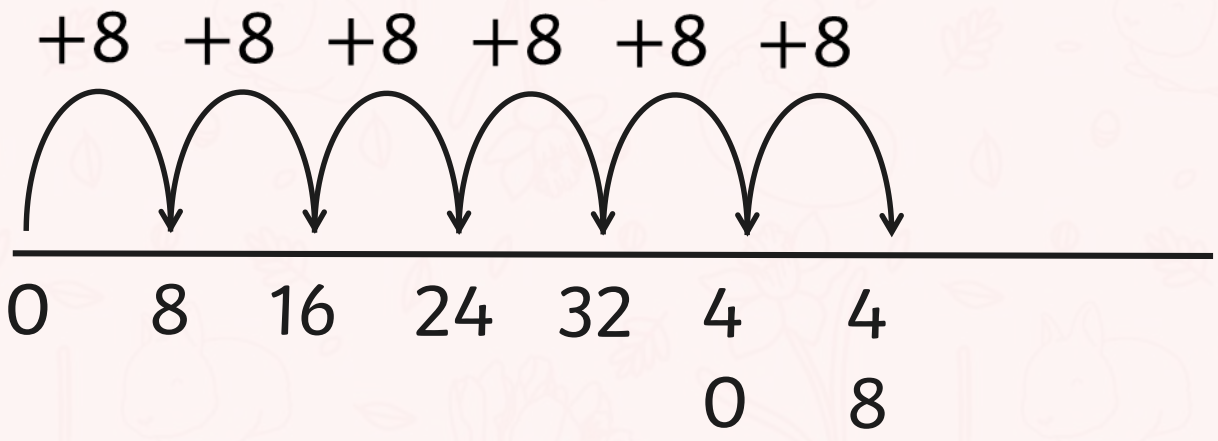

The children are exploring ways to calculate 6×8

twinkl.co.uk

The children are exploring ways to calculate 6×8

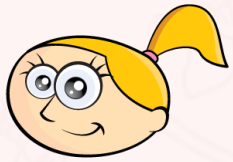

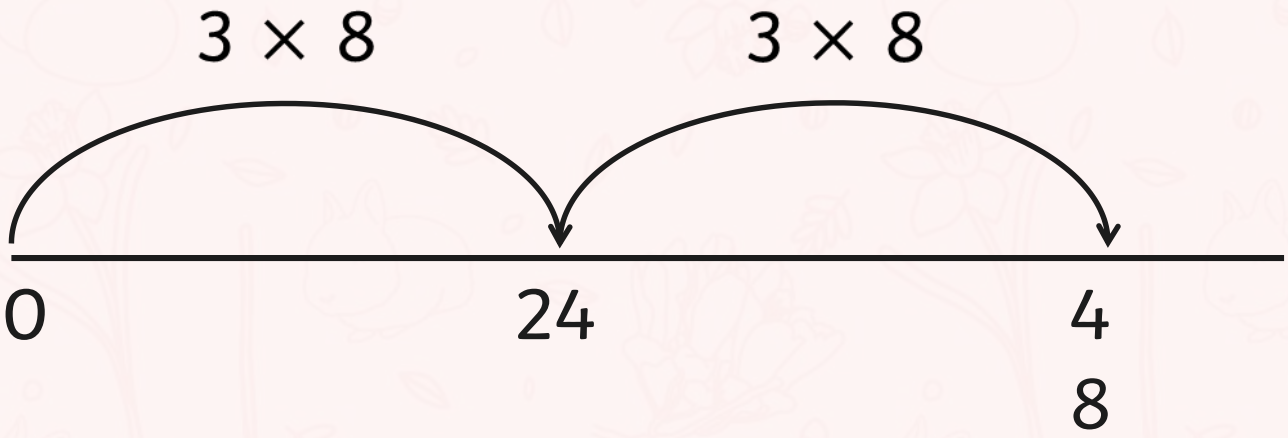

I know 6×8 is two lots of 3×8

twinkl.co.uk

The children are exploring ways to calculate 6×8

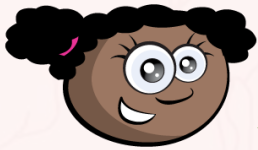

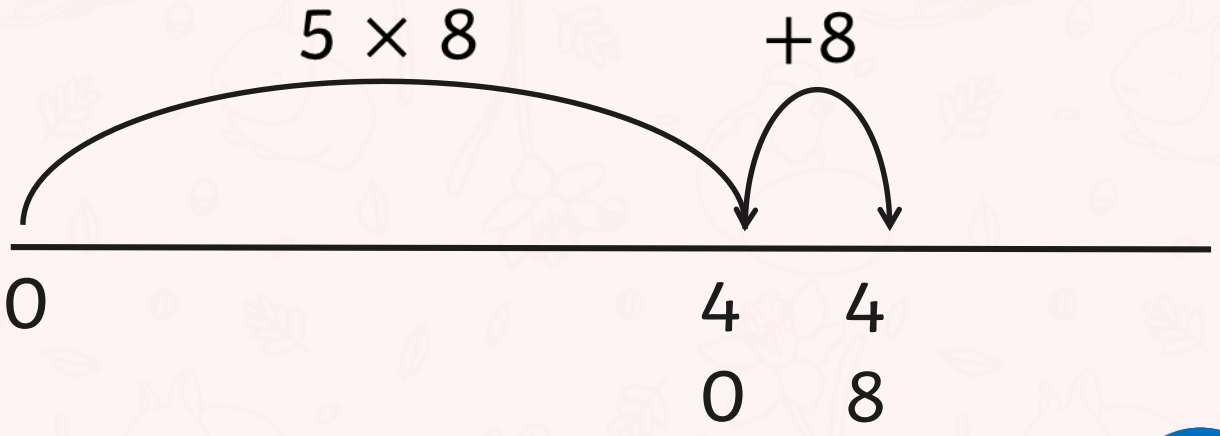

I know $5 \times 8 = 40$
then I added one more 8

Have a think

How many ways can you calculate 9×8?

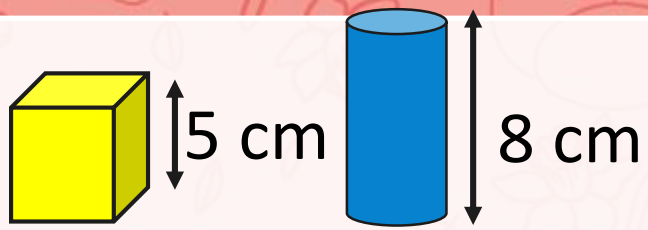

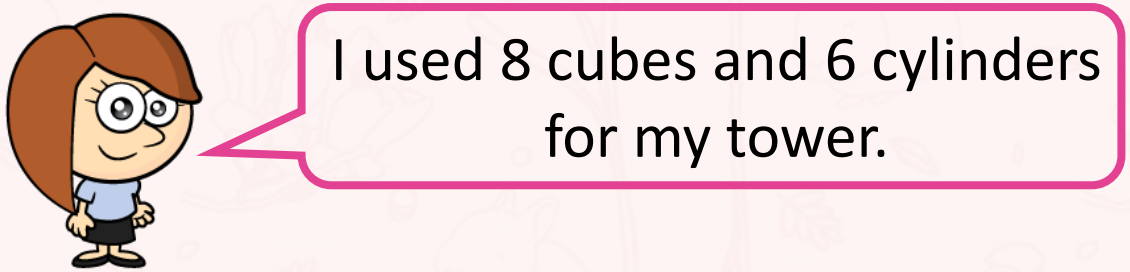

Rosie has built a tower using cubes and cylinders.

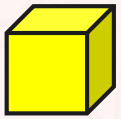

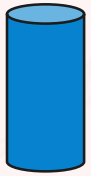

How tall is Rosie's tower?

$8 \times 5 = 40$ $6 \times 8 = 48$ $40 + 48 = 88$

The tower is 88 cm tall.

Have a think

$8 \times 8 = 64$

$4 \times 8 = 32$

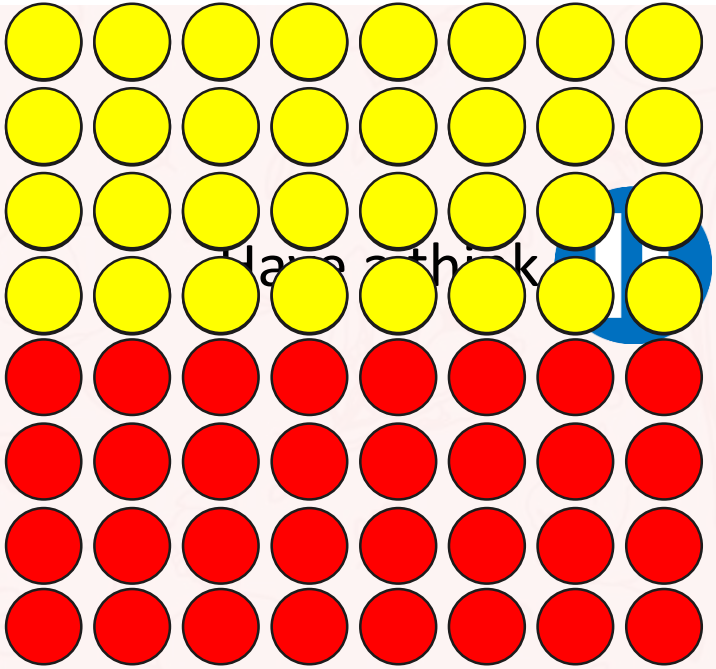

$4 \times 8 = 32$

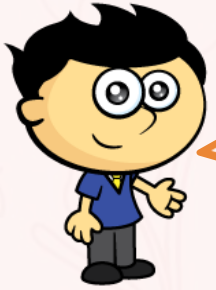

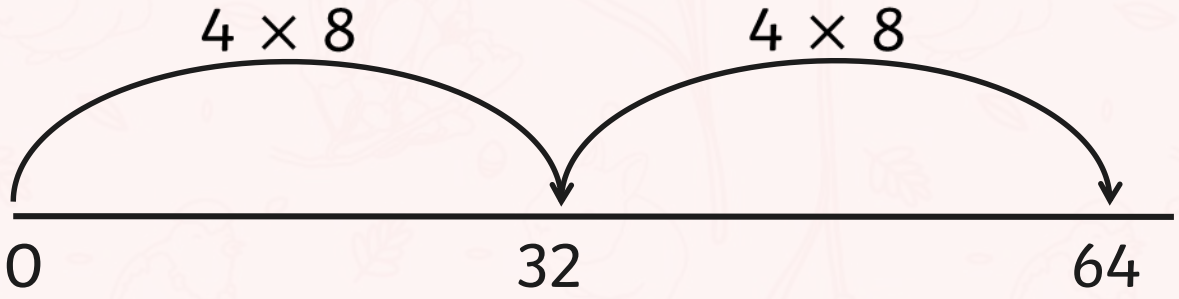

8 × 8 is the same as 4 × 8 × 2

$4 \times 8 \times 2 = 64$

Now complete your work sheet.

twinkl.co.uk

Now play Hit the Button game Times Tables x8.

https://www.topmarks.co.uk/maths-games/hit-the-button

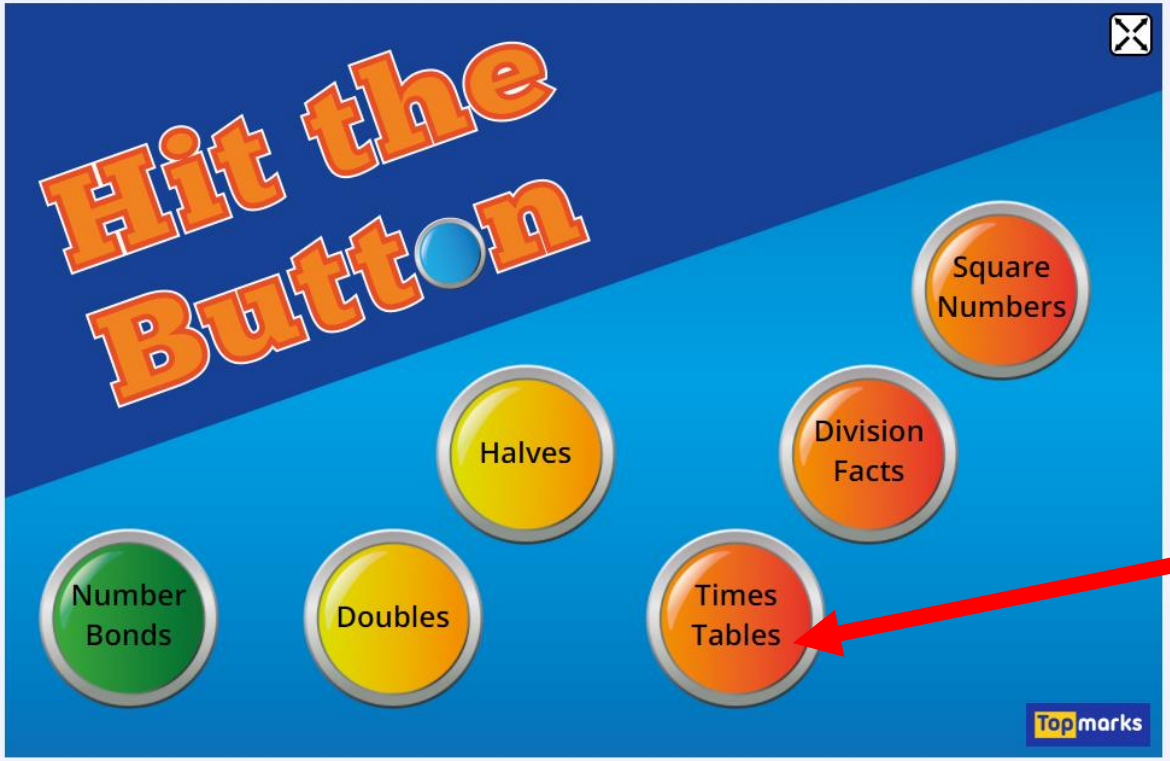