13.1.21

Red – Recap the 4 Times Table

twinkl.co.uk

True or False?

The 4 times table

All of the number sentences give the same answer as 4×12

$$4 \times 10 + 4 \times 2$$

$$4 \times 6 + 4 \times 6$$

$$4 \times 3 + 4 \times 3 + 4 \times 3 + 4 \times 3$$

$$4 \times 20 - 4 \times 8$$

White Rose Maths

twinkl.co.uk

True or False?

The 4 times table

True

All of the number sentences give the answer 48

White Rose Maths

twinkl.co.uk

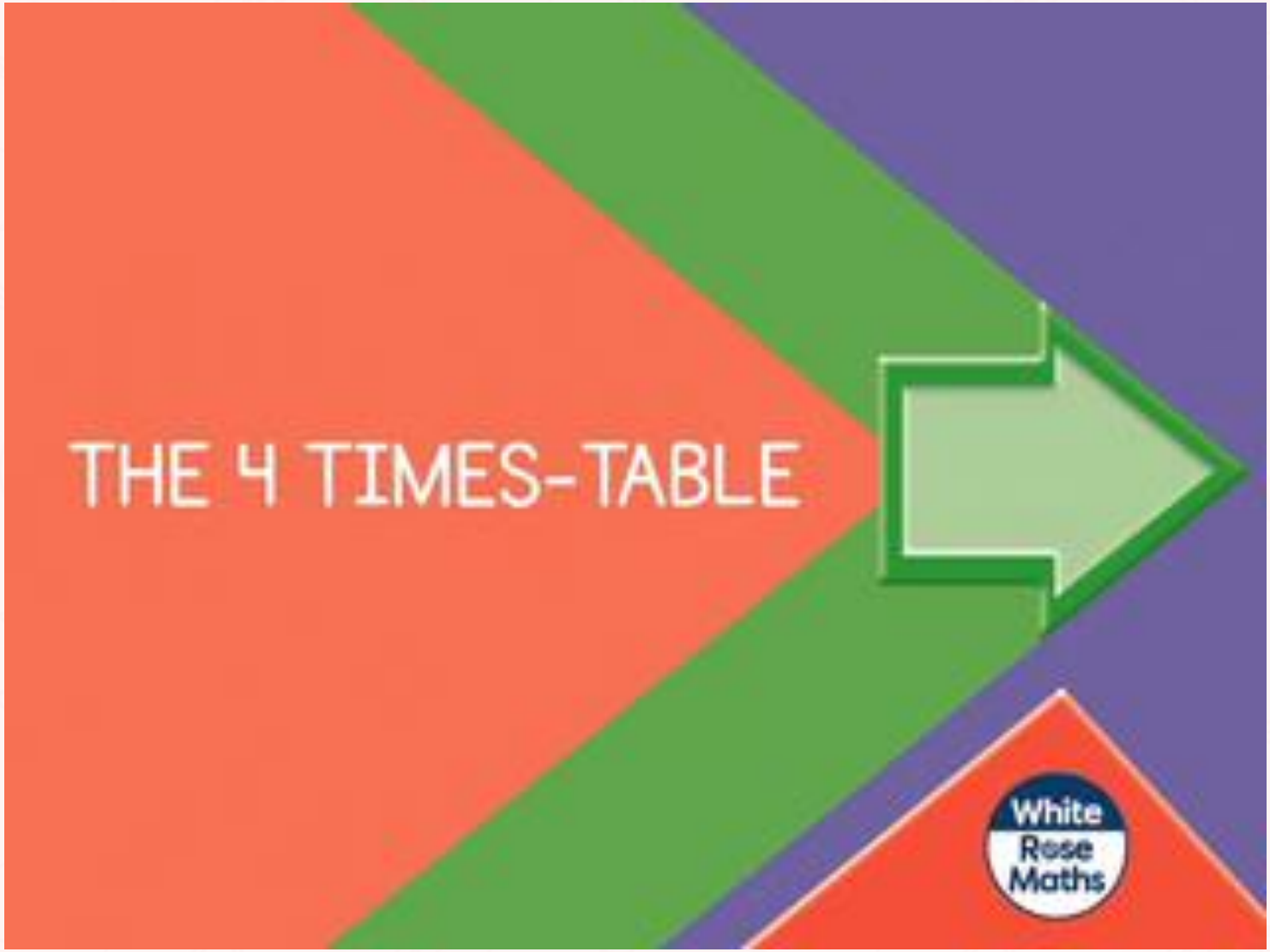

If you have problems watching this video please find the video file with today's activities.

1)

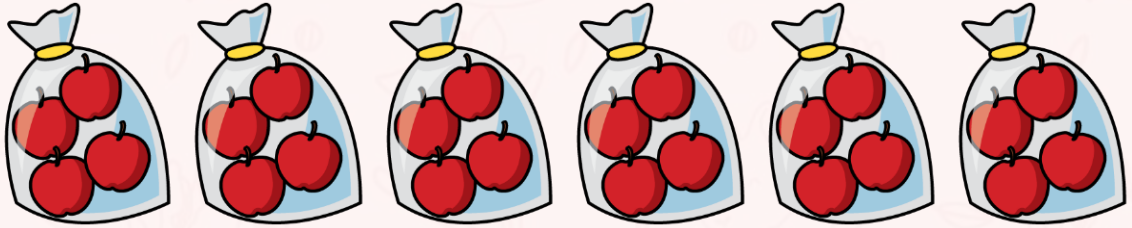

How many apples?

2)

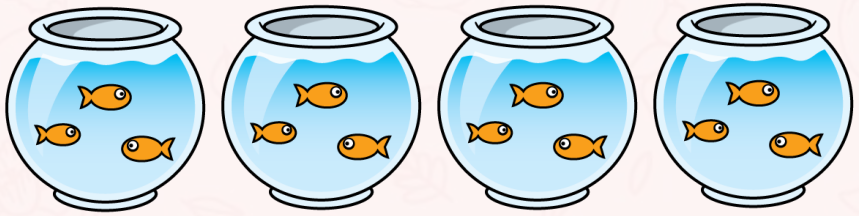

Write a multiplication equation to represent the fish.

3) Complete the number track.

4	8	12			24		32		40		48

twinkl.co.uk

1)

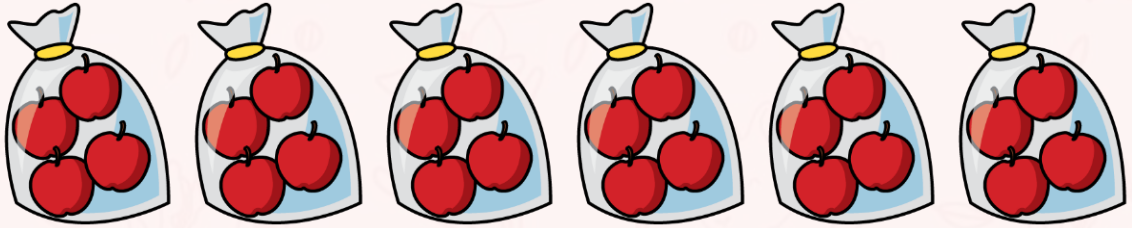

How many apples?

24

2)

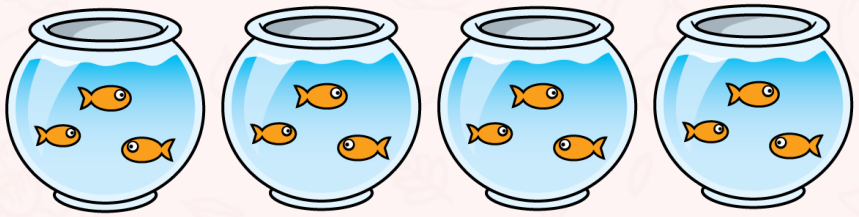

Write a multiplication equation to represent the fish.

$4 \times 3 = 12$

$3 \times 4 = 12$

3) Complete the number track.

4	8	12	16	20	24	28	32	36	40	44	48

twinkl.co.uk

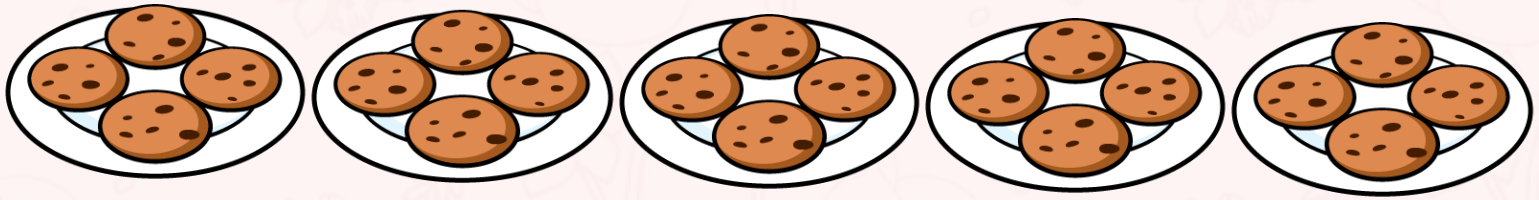

5 lots of 4 biscuits = 20 biscuit

$5 \times 4 = 20$ $4 \times 5 = 20$

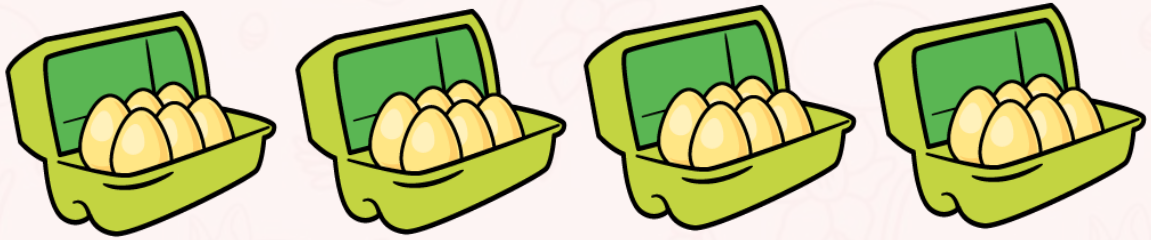

4 lots of 6 eggs = 24 eggs

$4 \times 6 = 24$ $6 \times 4 = 24$

twinkl.co.uk

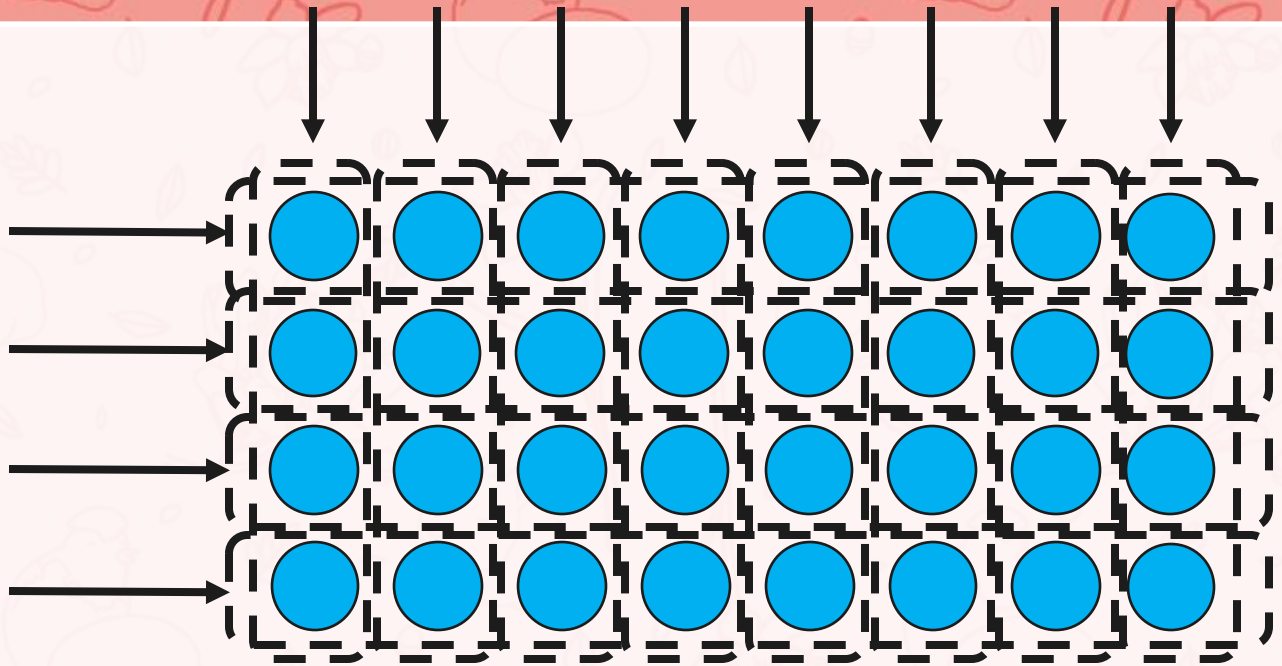

32 divided into 4 equal groups 4 rows of 8

$32 \div 4 = 8$ $4 \times 8 = 32$

32 divided into 8 equal groups 8 columns of 4

$32 \div 8 = 4$ $8 \times 4 = 32$

twinkl.co.uk

15 8 30 36 12 20 16 22 24 40 18

Multiples of 3

Multiples of 4

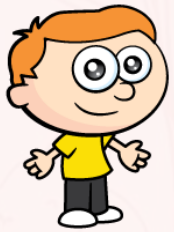

Have a think

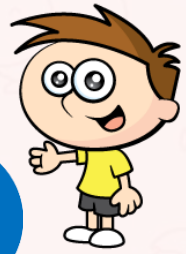

twinkl.co.uk

Which number is in the wrong place?

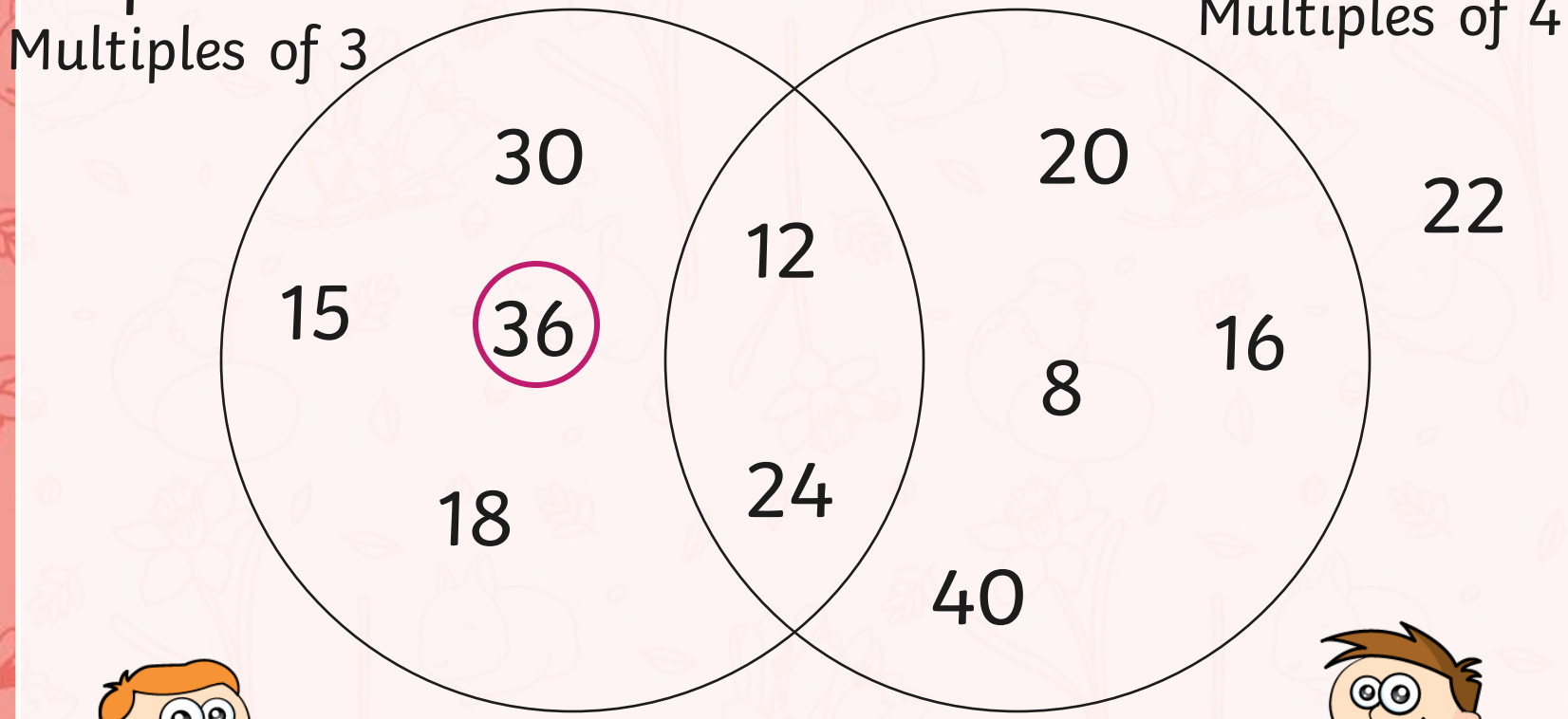

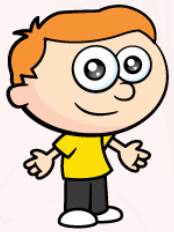

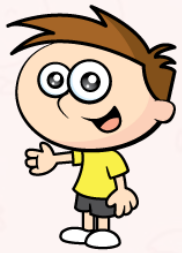

twinkl.co.uk

Which card has the greater value?

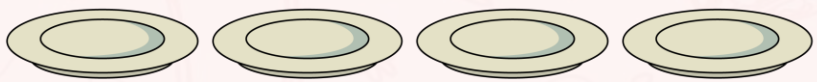

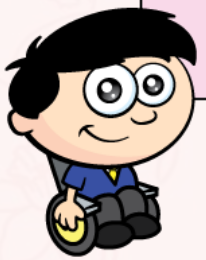

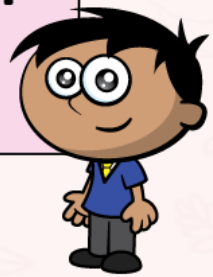

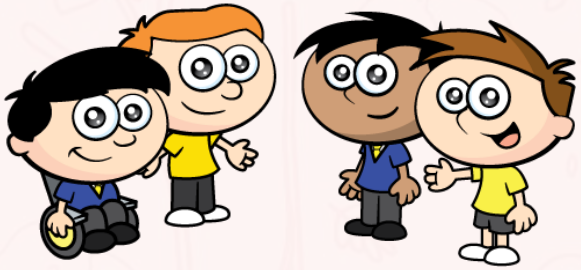

Have a think

0×4

$0 \div 4$

twinkl.co.uk

Which card has the greater value?

Have a think

0×4 = $0 \div 4$

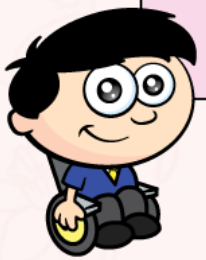

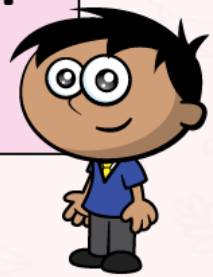

$0 + 0 + 0 + = 0$

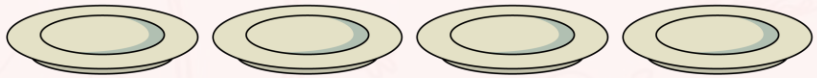

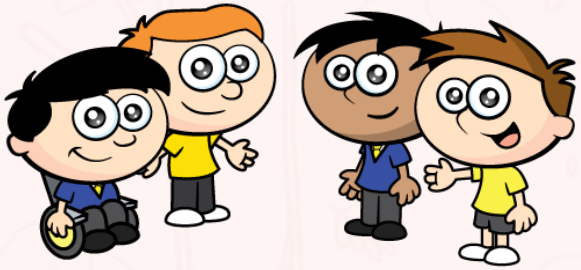

twinkl.co.uk

What is 15 × 4?

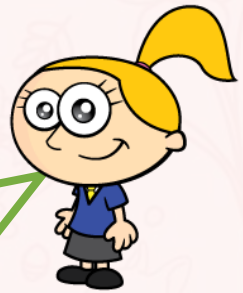

I started from 12 × 4 and counted up 3 more 4s

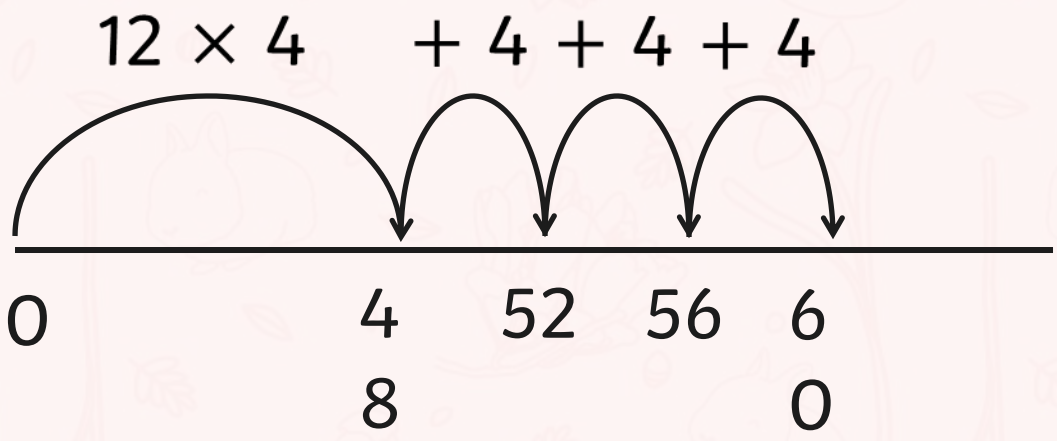

twinkl.co.uk

What is 15 × 4?

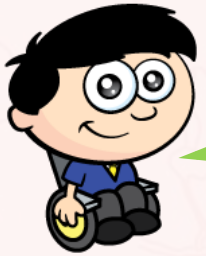

I added 10 × 4 and 5 × 4 to make 60

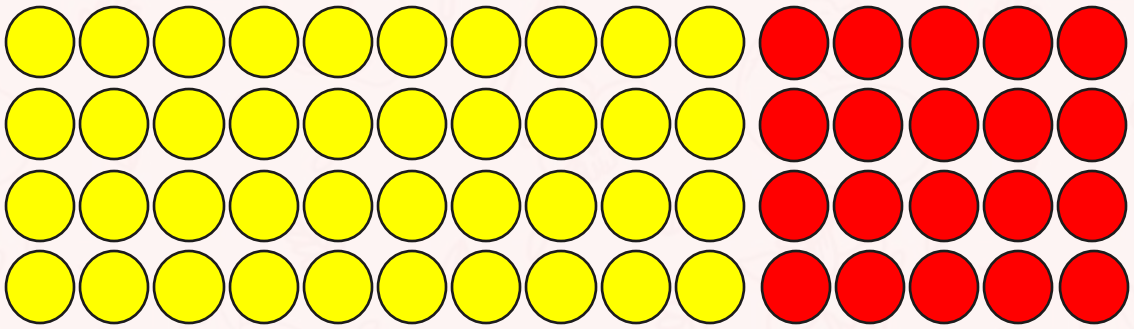

10 × 4 = 40

5 × 4 = 20

40 + 20 =

twinkl.co.uk

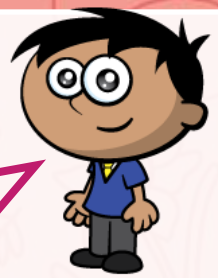

What is 15 × 4?

I doubled 15 and then doubled it again.

15	double →	15	15	double →	15	15	15	15

$2 \times 15 = 30$

$4 \times 15 = 60$

twinkl.co.uk

Now complete your work sheet.

twinkl.co.uk

Now work on Times Tables Rock Stars or Hit the Button x4

https://play.ttrockstars.com/auth/school/student/4331

https://www.topmarks.co.uk/maths-games/hit-the-button

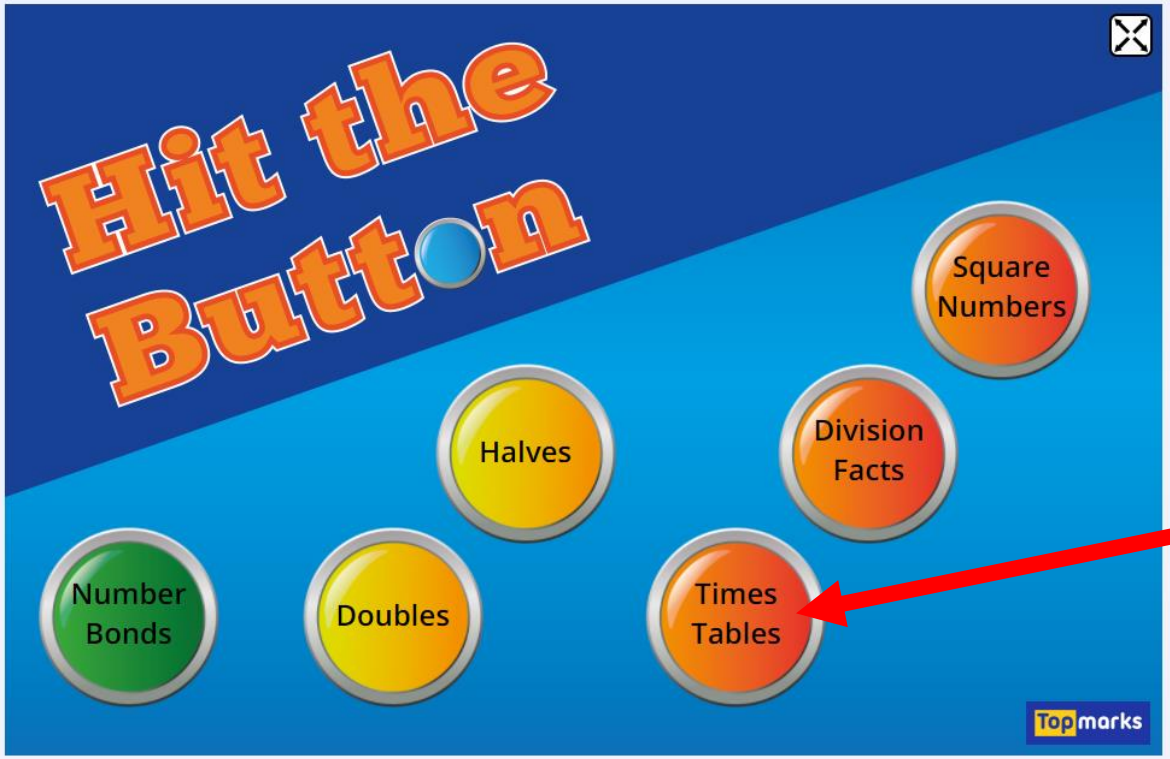